# Daily Maths Practice

## *Grade 3*

## Workbook 2

(Counting forwards and backwards, number words and number recognition and comparing numbers)

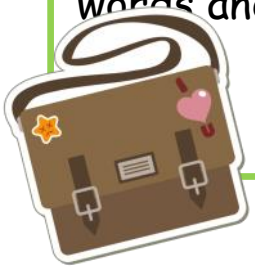

Copyright © 2014, StudyChamp. All rights reserved

# Weekly counting practice

Let's start with easy counting.

Get your pencils ready and put on your thinking caps!

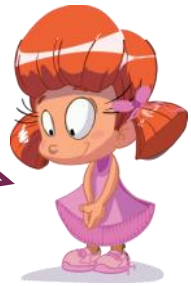

Count in 20's from number 380 to number 500.

| | | | | | | |
|---|---|---|---|---|---|---|
| 380 | | | | | | 500 |

Count in 50's from number 350 to number to number 1000.

| | | | | | | |
|---|---|---|---|---|---|---|
| 350 | | | | | | 650 |
| | | | | | | 1000 |

Count in 25's from number 125 to number 350.

| | | | | | | |
|---|---|---|---|---|---|---|
| 125 | | | | | | |
| | | 350 | | | | |

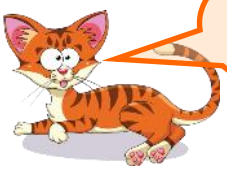

You are doing well!

Copyright © 2014, StudyChamp. All rights reserved

# Counting backwards

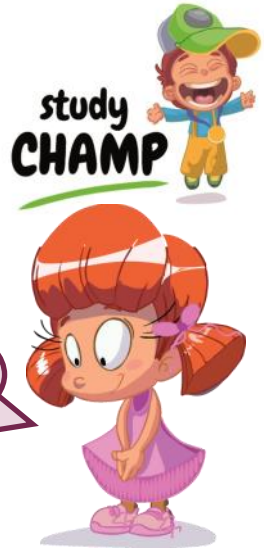


Counting backwards is as easy as 3, 2, 1!
Put your thinking caps on!
Ready, steady, GO!

Use the space in the blocks to write down the numbers when you count.

Count backwards in 10's from number 350 to number 130.

Count backwards in 20's from number 660 to number 320.

## Challenging practice

Count backwards in 50's from number 550 to number 0.

Copyright © 2014, StudyChamp. All rights reserved

# Test your number skills

Connect the correct answer on the right to the sum below each bag.

The first one has been done for you.

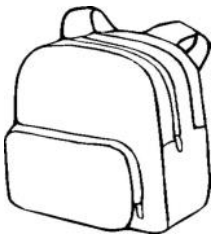

400 + 13 = _____

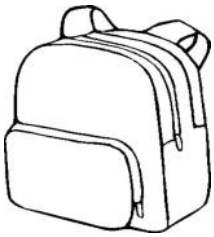

76 + 30 + 2 = _____

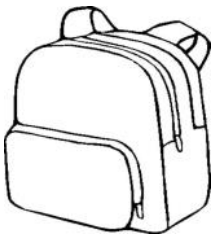

55 + 65 = _____

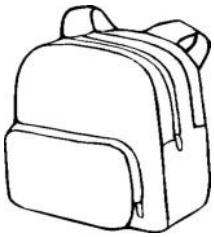

77 + 53 = _____

one hundred and eight

one hundred and twenty

one hundred and thirty

four hundred and thirteen

Copyright © 2014, StudyChamp. All rights reserved

# Comparing numbers

Find the answer to each basket pair and colour in the biggest the answer of the two.

56 + 71 = _____

39 + 94 = _____

66 + 36 =_____

88 + 6 = _____

11 + 59 = _____

95 + 13 =_____

Copyright © 2014, StudyChamp. All rights reserved

Day 1: Memo

Count forward in 20's from number 380 to number 500.

380, 400, 420, 440, 460, 480, 500.

Count forward in 50's from number 450 to number to number 1000.

350, 400, 450, 500, 550, 600, 650, 700, 750, 800, 850, 900, 950, 100.

Count forwards in 25's from number 125 to number 350.

125, 150, 175, 200, 225, 250, 275, 300, 325, 350.

Day 3: Memo

Count backwards in 10's from number 350 to number 130.

350, 340, 330, 320, 310, 300, 290, 280, 270, 260, 250, 240, 230, 220, 210, 200, 190, 180, 170, 160, 150, 140, 130.

Count backwards in 20's from number 660 to number 320.

660, 640, 620, 600, 580, 560, 540, 520, 500, 480, 460, 440, 420, 400, 380, 360, 340, 320.

Challenging practice

Count backwards in 50's from number 550 to number 0.

550, 500, 450, 400, 350, 300, 250, 200, 150, 100, 50, 0.

Copyright © 2014, StudyChamp. All rights reserved

## Day 3: Memo

| | |
|---|---|
| 400 + 13 = 413 | four hundred and thirteen |
| 76 + 30 + 2 = 108 | one hundred and eight |
| 55 + 65 = 120 | one hundred and twenty |
| 77 + 53 = 130 | one hundred and thirty |

## Day 4: Memo

| | |
|---|---|
| 56 + 71 = 127 | 39 + 94 = 133 |
| 66 + 36 = 102 | 88 + 6 = 94 |
| 11 + 59 = 70 | 95 + 13 = 108 |

Copyright © 2014, StudyChamp. All rights reserved