Basic Fractions

Look at the fractions in the block below and match them with the correct shaded fractions.

$\frac{1}{2}$	$\frac{1}{4}$	$\frac{3}{6}$	$\frac{2}{6}$
$\frac{6}{6}$	$\frac{3}{4}$	$\frac{9}{12}$	$\frac{1}{3}$

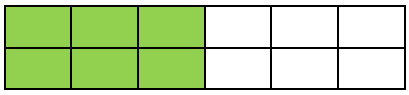

_____

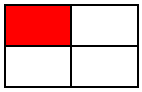

_____

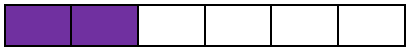

_____

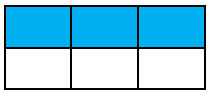

_____

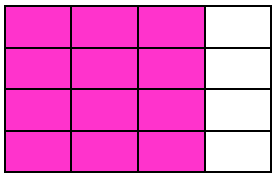

_____

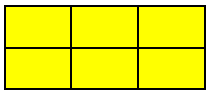

_____

Now it is your turn to shade the blocks as instructed:

1
2

1
4

3
4

8
8

Copyright © 2014, StudyChamp. All rights reserved

Basic Fractions (Memo)

Look at the fractions in the block below and match them with the correct shaded fractions.

$\frac{1}{2}$	$\frac{1}{4}$	$\frac{3}{6}$	$\frac{2}{6}$
$\frac{6}{6}$	$\frac{3}{4}$	$\frac{9}{12}$	$\frac{1}{3}$

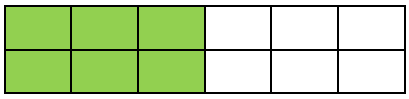

$\frac{6}{12}$ or $\frac{1}{2}$

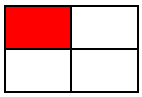

$\frac{1}{4}$

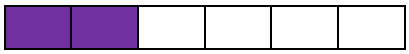

$\frac{2}{6}$ or $\frac{1}{3}$

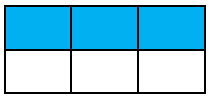

$\frac{3}{6}$ or $\frac{1}{3}$

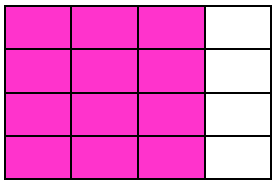

$\frac{9}{12}$ or $\frac{3}{4}$

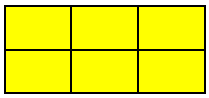

$\frac{6}{6}$ or 1

Now it is your turn to shade the blocks as instructed:

$\frac{1}{2}$

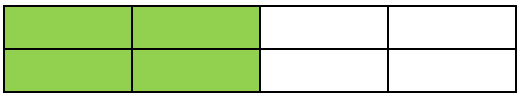

$\frac{1}{4}$

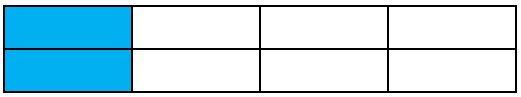

$\frac{3}{4}$

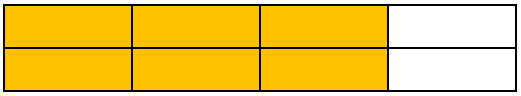

$\frac{8}{8}$

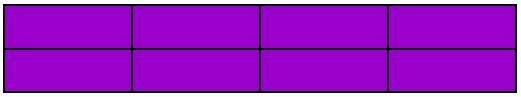

Copyright © 2014, StudyChamp. All rights reserved